Return by Friday, 5/27/16

Name _____

Weekly Math HW

Count the square units to find the area.

1. 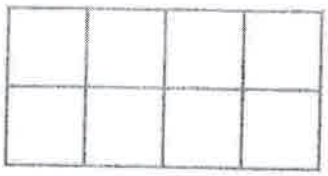

_____ square units

2. 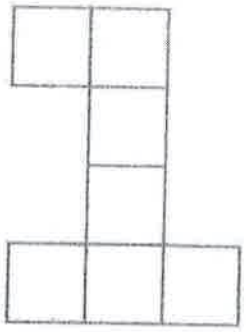

_____ square units

3. 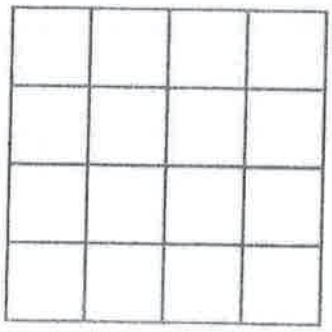

_____ square units

4. 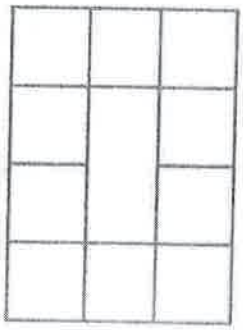

_____ square units

5. 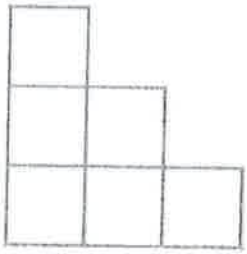

_____ square units

6. 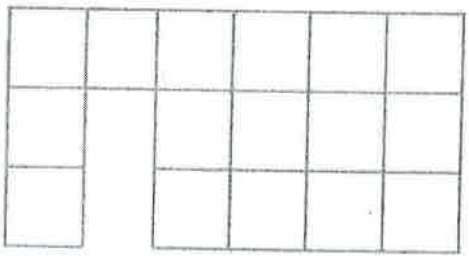

_____ square units

☆ **Tell how you got your answers.**

Unit 24 • Common Core Mathematics Grade 3 • ©2012 Newmark Learning, LLC

Name _____

Draw a figure to match the area.

1. 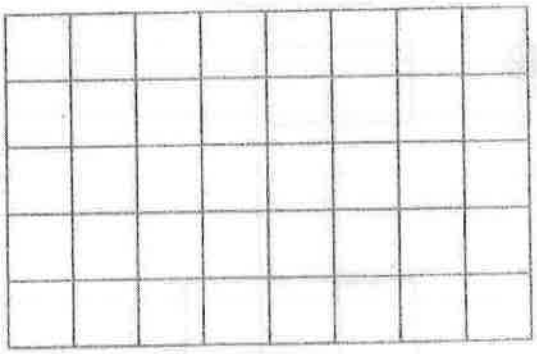

4 square units

2. 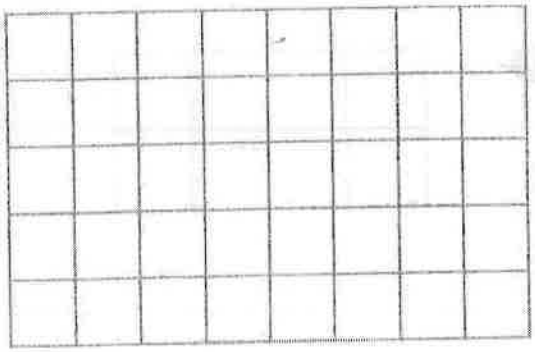

9 square units

3. 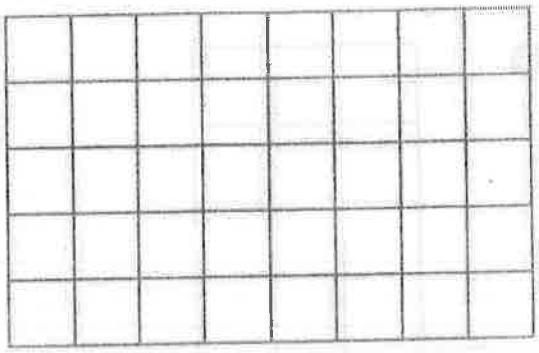

8 square units

4. 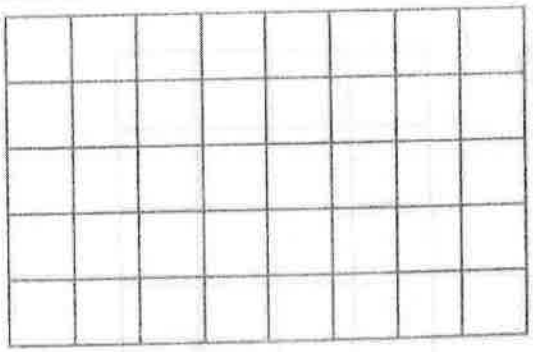

12 square units

5. 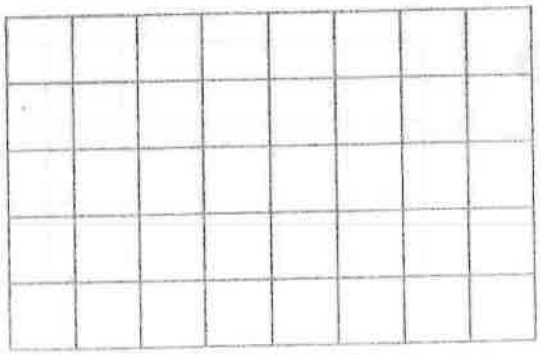

14 square units

6. 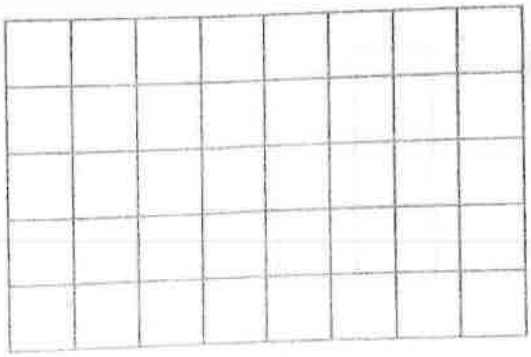

18 square units

☆ **Tell how you know your figure shows an area of 12 square units.**